Previous Year Topic-wise SSC CGL 2022

Smart Practice Question Series

Asian Online Smart Practice

GENERAL INTELLIGENCE AND REASONING

Chapter 8 : Mirror Image

Mirror Image

SSC CGL Tier-1

1 Dec, 2022 Shift 1 (9:00-10:00 am)

1. Select the correct mirror image of the given combination when the minor is placed at 'PQ' as shown below.

P
BLZK541M
Q

A. BLZK541M

B. BIZK54ML

C. BLZK54M1

D. BLZK54ML

Asian Online Smart Practice

Mirror Image

SSC CGL Tier-1

1 Dec, 2022 Shift 2 (11:45 am-12:45 pm)

2.

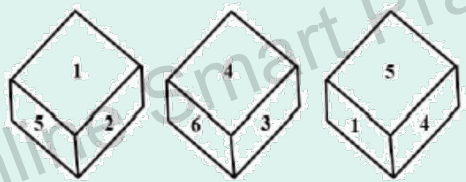

Figure 1 Figure 2 Figure 3

Three different positions of the same dice are shown. Find the number on the face opposite the face showing '2'.

A. 4
B. 5
C. 1
D. 3

Asian Online Smart Practice

Mirror Image

SSC CGL Tier-1

1 Dec, 2022 Shift 3 (2:30 -3:30 pm)

3.

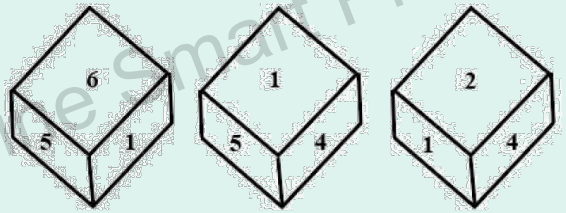

Figure 1 Figure 2 Figure 3

Three different positions of the same dice are shown. Find the number on the face opposite the face showing '1'.

A. 2
B. 4
C. 6
D. 3

Asian Online Smart Practice

Mirror Image

SSC CGL Tier-1

1 Dec, 2022 Shift 4 (5:30-6:30 pm)

4.

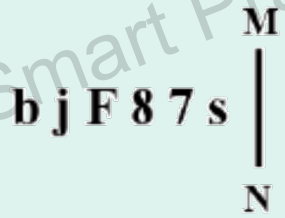

Select the correct mirror image of the given combination when the mirror is placed at line 'MN' as shown.

A. 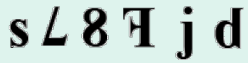

B. 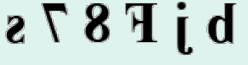

C. 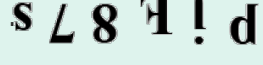

D. 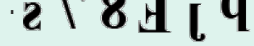

Asian Online Smart Practice

Mirror Image

SSC CGL Tier-1

2 Dec, 2022 Shift 1 (9:00-10:00 am)

5.

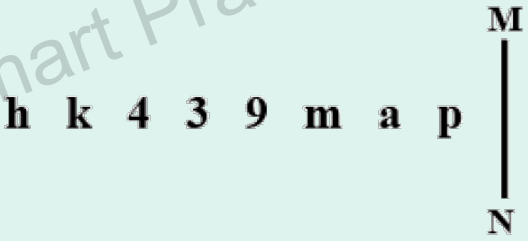

Select the correct mirror image of the given combination when the mirror is placed at MN as shown below.

A. 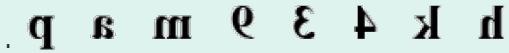

B. 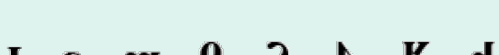

C. 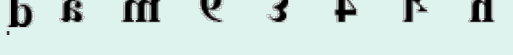

D. 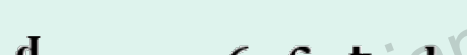

Asian Online Smart Practice

Mirror Image

SSC CGL Tier-1

2 Dec, 2022 Shift 2 (11:45-12:45 pm)

6.

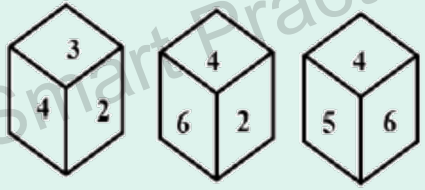

Figure 1 Figure 2 Figure 3

Three different positions of the same dice are shown (figures 1 to 3). Find the number on the face opposite to the face having '1' .

A. 3
B. 6
C. 5
D. 4

Asian Online Smart Practice

Mirror Image

SSC CGL Tier-1

2 Dec, 2022 Shift 2 (11:45-12:45 pm)

7.

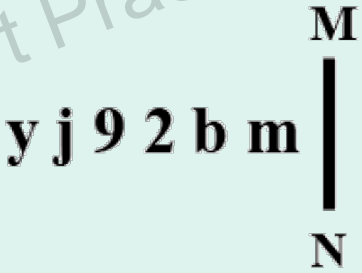

Select the correct mirror image of the given combination when the mirror is placed at Line MN as shown.

A. 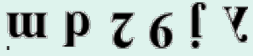

B. 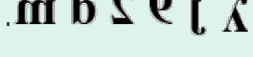

C. 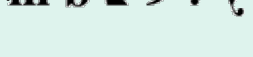

D.

Asian Online Smart Practice

Mirror Image

SSC CGL Tier-1

2 Dec, 2022 Shift 3 (2:30 -3:30 pm)

8.

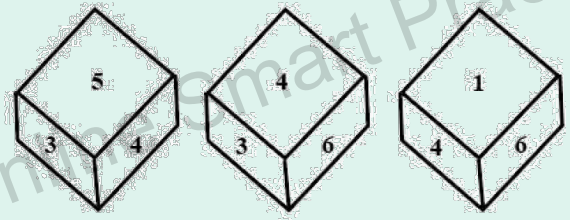

Figure 1 Figure 2 Figure 3

Three different positions of the same dice are shown. Find the number on the face opposite the face showing '3'.

A. 6
B. 1
C. 4
D. 5

Asian Online Smart Practice

Mirror Image

SSC CGL Tier-1

2 Dec, 2022 Shift 3 (2:30 -3:30 pm)

9.

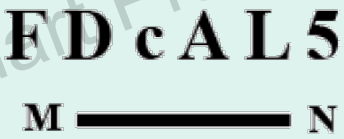

Select the correct mirror image of the given when the mirror is placed at MN as shown below.

A. 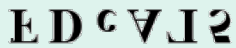

B. 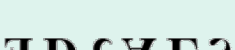

C. 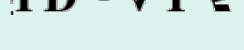

D. 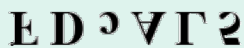

Asian Online Smart Practice

Mirror Image

SSC CGL Tier-1

2 Dec, 2022 Shift 4 (5:30-6:30 pm)

10.

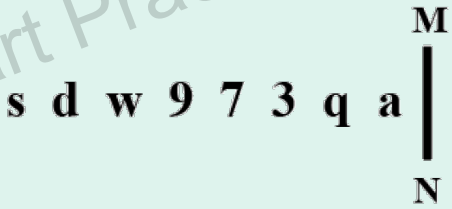

Select the correct mirror image of the given combination when the mirror is placed at MN as shown below.

A. 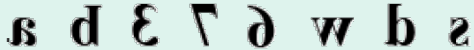

B. 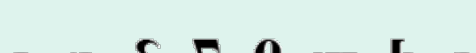

C. 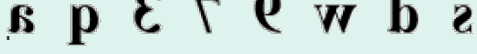

D. 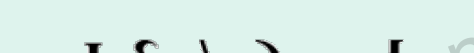

Asian Online Smart Practice

Mirror Image

SSC CGL Tier-1

3 Dec, 2022 Shift 1 (9:00-10:00 am)

11.

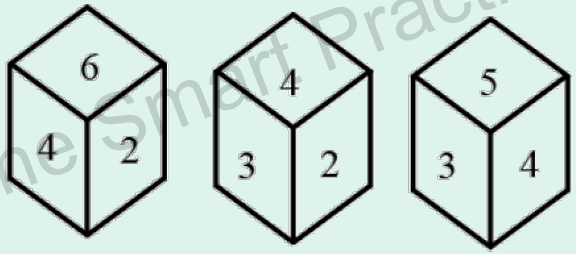

Figure 1 Figure 2 Figure 3

Three different positions of the same dice are shown (figures 1 to 3). Find the number on the face opposite to the face having '1'.

A. 6
B. 4
C. 5
D. 3

Asian Online Smart Practice

Mirror Image

SSC CGL Tier-1

3 Dec, 2022 Shift 1 (9:00-10:00 am)

12.

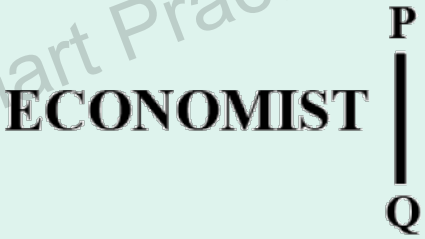

Select the correct mirror image of the given combination when the mirror is placed at 'PQ' as shown below.

A. 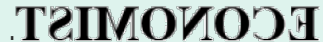

B. 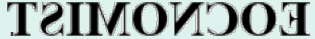

C. 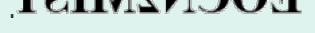

D. 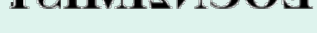

Asian Online Smart Practice

Mirror Image

SSC CGL Tier-1

3 Dec, 2022 Shift 3 (2:30 -3:30 pm)

13. Select the correct mirror image of the given combination when the mirror is placed at 'PQ' as shown below.

THANKFUL

P

Q

A. ⅃UƎ⅄ИAHT

B. ⅃UƎ⅄AИHT

C. IUƎIKИAHT

D. ⅃UIƎ⅄AИHT

Asian Online Smart Practice

Mirror Image

SSC CGL Tier-1

3 Dec, 2022 Shift 4 (5:30-6:30 pm)

14.

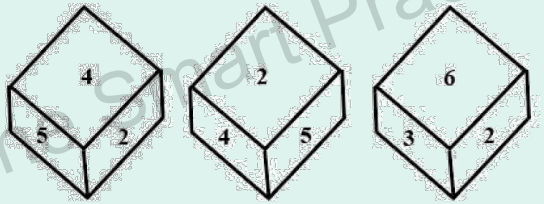

Figure 1 Figure 2 Figure 3

Three different positions of the same dice are shown. Find the number on the face opposite the face showing '2'.

A. 5
B. 4
C. 3
D. 1

Asian Online Smart Practice

Mirror Image

SSC CGL Tier-1

5 Dec, 2022 Shift 1 (9:00-10:00 am)

15.

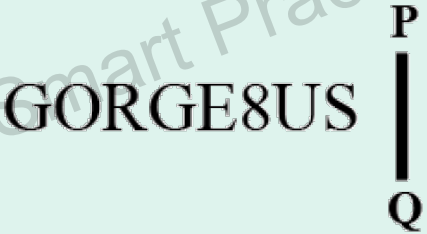

Select the correct minor image of the given combination when the mirror is placed at 'PQ' as shown below.

A. 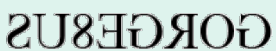

B. 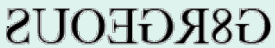

C. 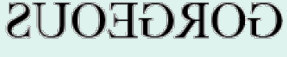

D. 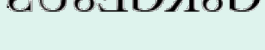

Asian Online Smart Practice

Mirror Image

SSC CGL Tier-1

5 Dec, 2022 Shift 1 (9:00-10:00 am)

16.

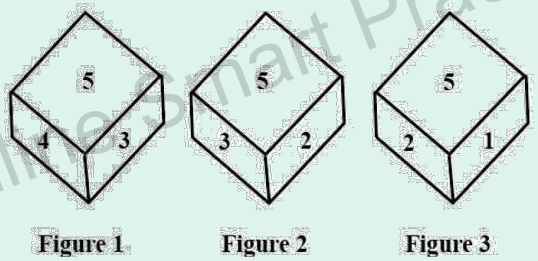

Three different positions of the same dice are shown. Find the number on the face opposite the face showing '5'.

A. 2
B. 1
C. 6
D. 3

Asian Online Smart Practice

Mirror Image

SSC CGL Tier-1

5 Dec, 2022 Shift 3 (2:30 -3:30 pm)

17.

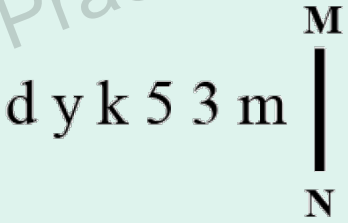

Select the correct mirror image of the given combination when the mirror is placed at line MN as shown.

A. 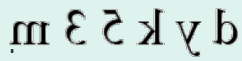

B. 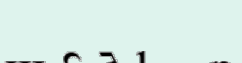

C. 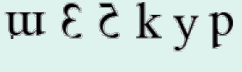

D. 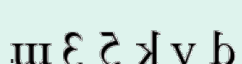

Asian Online Smart Practice

Mirror Image

SSC CGL Tier-1

5 Dec, 2022 Shift 3 (2:30 -3:30 pm)

18.

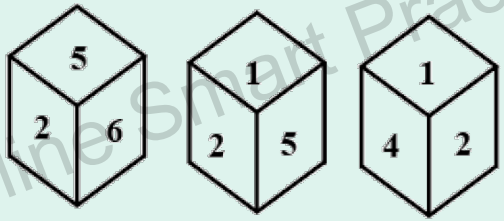

Figure 1 Figure 2 Figure 3

Three different positions of the same dice are shown (figures 1 to 3). Find the number on the face opposite to the face having '3'.

A. 1
B. 2
C. 5
D. 6

Asian Online Smart Practice

Mirror Image

SSC CGL Tier-1

5 Dec, 2022 Shift 4 (5:30-6:30 pm)

19.

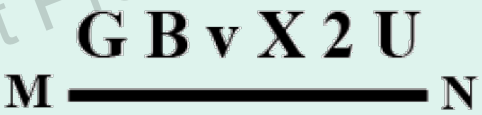

Select the correct mirror image of the given figure when the mirror is placed at MN as shown below.

A. 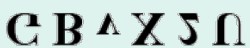

B. 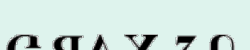

C.

D. 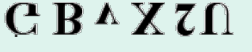

Asian Online Smart Practice

Mirror Image

SSC CGL Tier-1

5 Dec, 2022 Shift 4 (5:30-6:30 pm)

20.

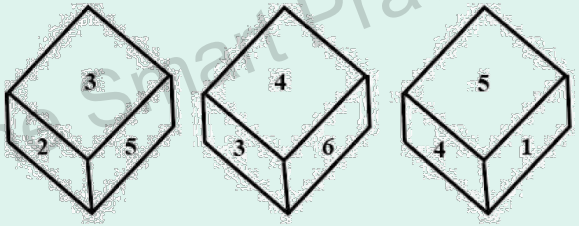

Figure 1 Figure 2 Figure 3

Three different positions of the same dice are shown. Find the number on the face opposite the face showing '2'.

A. 4
B. 5
C. 6
D. 1

Asian Online Smart Practice

Mirror Image

SSC CGL Tier-1

5 Dec, 2022 Shift 4 (5:30-6:30 pm)

21. Select the correct mirror image of the given combination when the mirror is placed at 'PQ' as shown below.

FURN7TURE

P

Q

A. 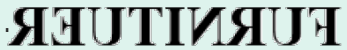

B. 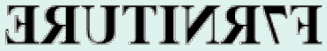

C. 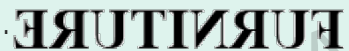

D. 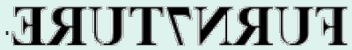

Asian Online Smart Practice

Mirror Image

SSC CGL Tier-1

6 Dec, 2022 Shift 1 (9:00-10:00 am)

22.

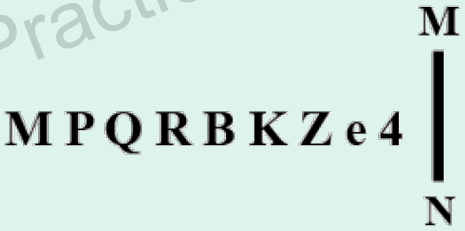

Select the correct mirror image of the given combination when the mirror is placed at 'MN' as shown below.

A. 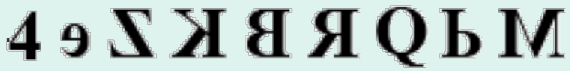

B. 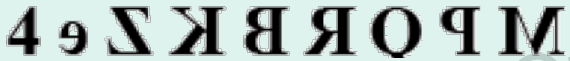

C. 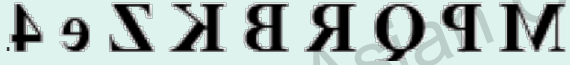

D. 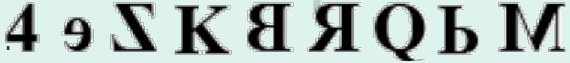

Asian Online Smart Practice

Mirror Image

SSC CGL Tier-1

6 Dec, 2022 Shift 1 (9:00-10:00 am)

23.

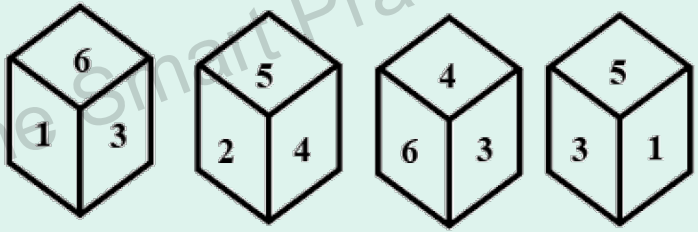

Four different positions of the same dice are shown, the six faces of which are numbered 1 to 6. Select the number that will be on the face opposite to the one showing '4'.

A. 1
B. 2
C. 3
D. 5

Asian Online Smart Practice

Mirror Image

SSC CGL Tier-1

6 Dec, 2022 Shift 2 (11:45-12:45 pm)

24.

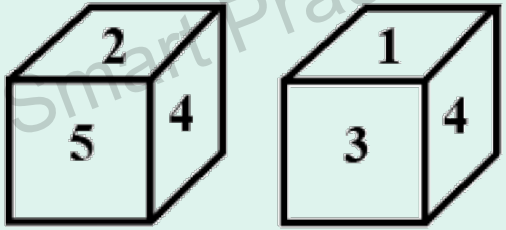

Two positions of the same cubical block are shown. When '6' is at the top, which number will be at the bottom?

A. 4
B. 2
C. 3
D. 5

Asian Online Smart Practice

Mirror Image

SSC CGL Tier-1

6 Dec, 2022 Shift 4 (5:30-6:30 pm)

25.

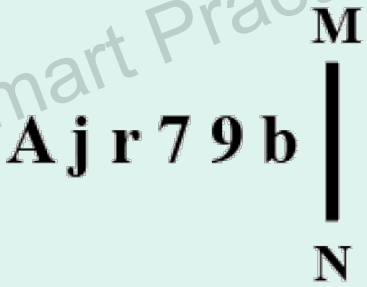

Select the correct mirror image of the given combination when the mirror is placed at line MN as shown.

A. 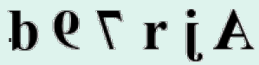

B. 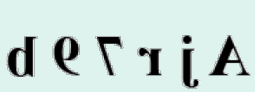

C. 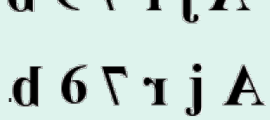

D. 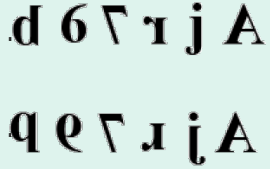

Asian Online Smart Practice

Mirror Image

SSC CGL Tier-1

6 Dec, 2022 Shift 4 (5:30-6:30 pm)

26.

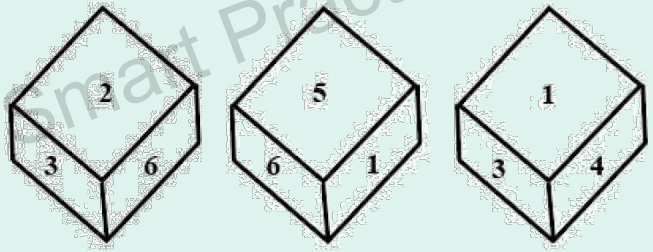

Figure 1 Figure 2 Figure 3

Three different positions of the same dice are shown. Find the number on the face opposite the face showing '3'.

A. 1
B. 2
C. 5
D. 4

Asian Online Smart Practice

Mirror Image

SSC CGL Tier-1

7 Dec, 2022 Shift 1 (9:00-10:00 am)

27.

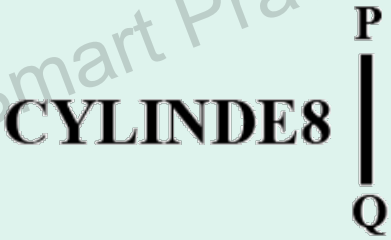

Select the correct mirror image of the given combination when the mirror is placed at 'PQ' as shown below.

A. 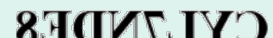

B. 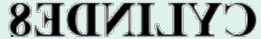

C. 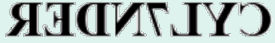

D. 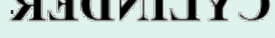

Asian Online Smart Practice

Mirror Image

SSC CGL Tier-1

7 Dec, 2022 Shift 1 (9:00-10:00 am)

28.

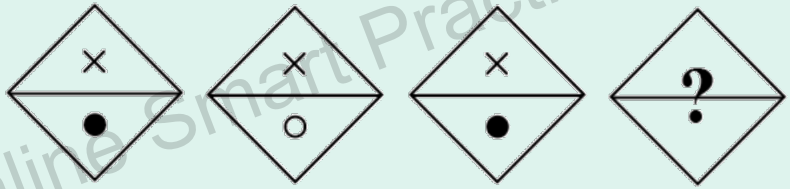

Select the figure that will replace the question mark (?) in the following figure series.

A. 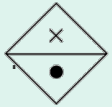

B. 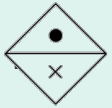

C. 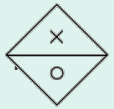

D. 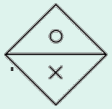

Asian Online Smart Practice

Mirror Image

SSC CGL Tier-1

7 Dec, 2022 Shift 1 (9:00-10:00 am)

29.

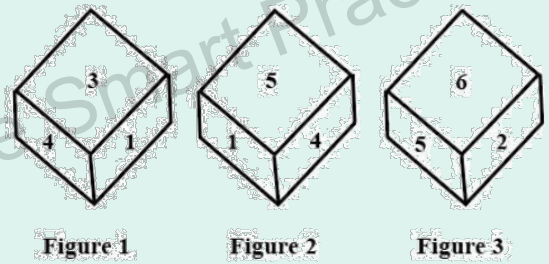

Three different positions of the same dice are shown. Find the number on the face opposite the face showing '5'.

A. 4
B. 3
C. 6
D. 1

Asian Online Smart Practice

Mirror Image

SSC CGL Tier-1

7 Dec, 2022 Shift 1 (9:00-10:00 am)

30.

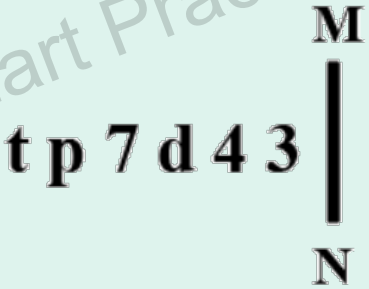

Select the correct mirror image of the given combination when the mirror is placed at line MN as shown.

A. 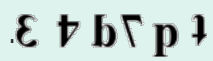

B. 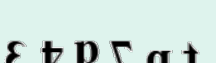

C. 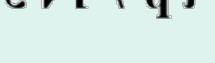

D. 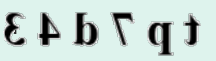

Asian Online Smart Practice

Mirror Image

SSC CGL Tier-1

7 Dec, 2022 Shift 2 (11:45-12:45 pm)

31.

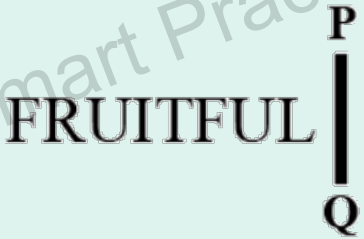

Select the correct mirror image of the given combination when the mirror is placed at 'PQ' as shown below.

A. 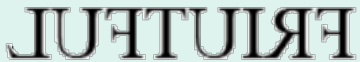

B. 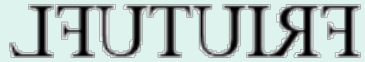

C. 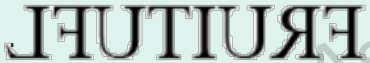

D. 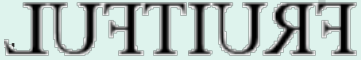

Asian Online Smart Practice

Mirror Image

SSC CGL Tier-1

7 Dec, 2022 Shift 2 (11:45-12:45 pm)

32.

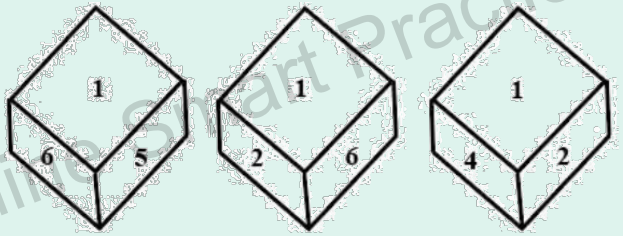

Figure 1 Figure 2 Figure 3

Three different positions of the same dice are shown. Find the number on the face opposite the face having '3'.

A. 1
B. 2
C. 5
D. 6

Asian Online Smart Practice

Mirror Image

SSC CGL Tier-1

7 Dec, 2022 Shift 3 (2:30 -3:30 pm)

33.

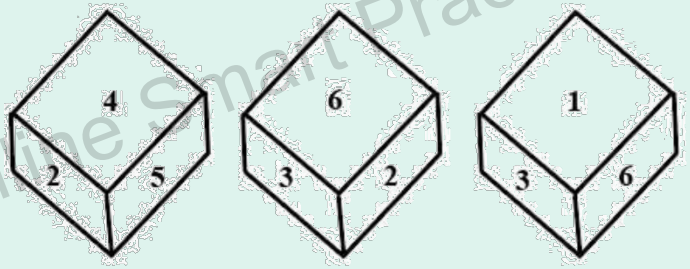

Figure 1 Figure 2 Figure 3

Three different positions of the same dice are shown. Find the number on the face opposite the face showing '2'.

A. 1
B. 6
C. 3
D. 4

Asian Online Smart Practice

Mirror Image

SSC CGL Tier-1

7 Dec, 2022 Shift 4 (5:30-6:30 pm)

34.

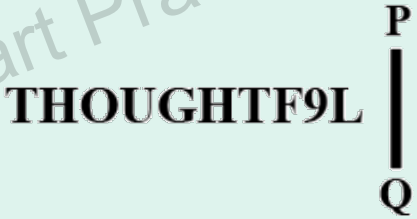

Select the correct mirror image of the given combination when the mirror is placed at 'PQ' as shown below.

A. 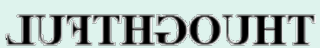

B. 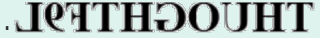

C. 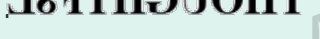

D. 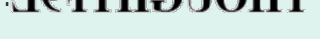

Asian Online Smart Practice

Mirror Image

SSC CGL Tier-1

7 Dec, 2022 Shift 4 (5:30-6:30 pm)

35.

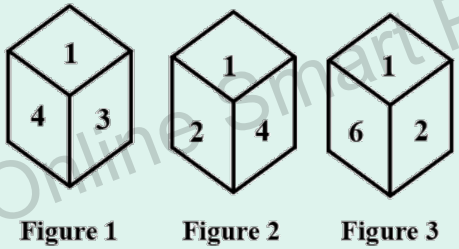

Three different positions of the same dice are shown (figures 1 to 3). Find the number on the face opposite to the face having '5' .

A. 4
B. 3
C. 6
D. 1

Asian Online Smart Practice

Mirror Image

SSC CGL Tier-1

8 Dec, 2022 Shift 1 (9:00-10:00 am)

36.

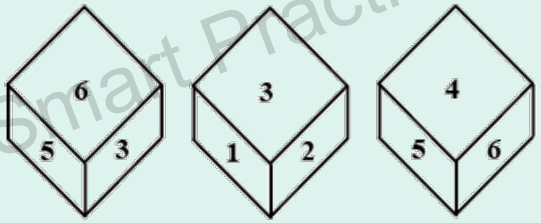

Figure 1 Figure 2 Figure 3

Three different positions of the same dice are shown. Find the number on the face opposite the face showing '4'.

A. 1
B. 3
C. 6
D. 2

Asian Online Smart Practice

Mirror Image

SSC CGL Tier-1

8 Dec, 2022 Shift 3 (2:30 -3:30 pm)

37.

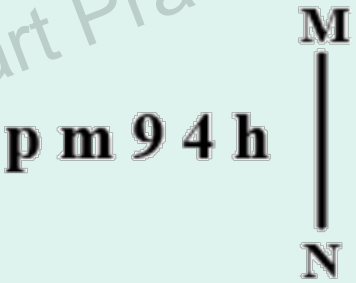

Select the correct mirror image of the given combination when the mirror is placed at line MN as shown.

A. 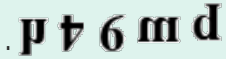

B. 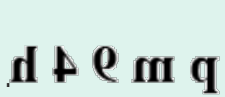

C. 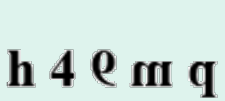

D. 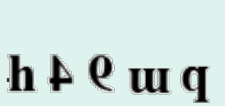

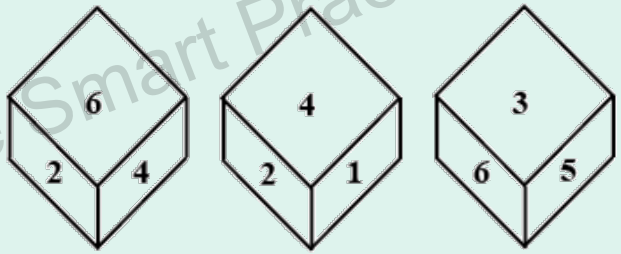

Figure 1 Figure 2 Figure 3

Asian Online Smart Practice

Mirror Image

SSC CGL Tier-1

8 Dec, 2022 Shift 3 (2:30 -3:30 pm)

38. Three different positions of the same dice are shown. Find the number on the face opposite the face showing ' 1'.

A. 6
B. 3
C. 2
D. 4

Asian Online Smart Practice

Mirror Image

SSC CGL Tier-1

8 Dec, 2022 Shift 3 (2:30 -3:30 pm)

39.

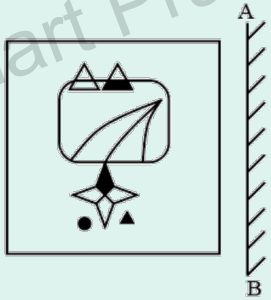

Select the correct mirror image of the given figure when the mirror is placed at 'AB' as shown.

A. 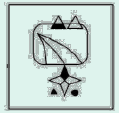

B. 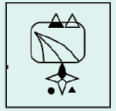

C. 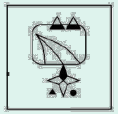

D. 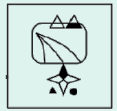

Asian Online Smart Practice

Mirror Image

SSC CGL Tier-1

8 Dec, 2022 Shift 4 (5:30-6:30 pm)

40.

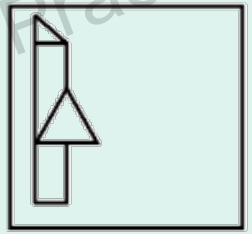

Select the correct mirror image of die given figure when rhe mirror is placed at the right side of the figure.

A. 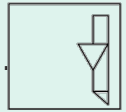

B. 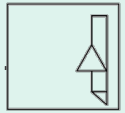

C. 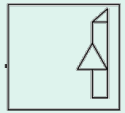

D. 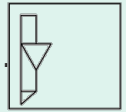

Asian Online Smart Practice

Mirror Image

SSC CGL Tier-1

8 Dec, 2022 Shift 4 (5:30-6:30 pm)

41.

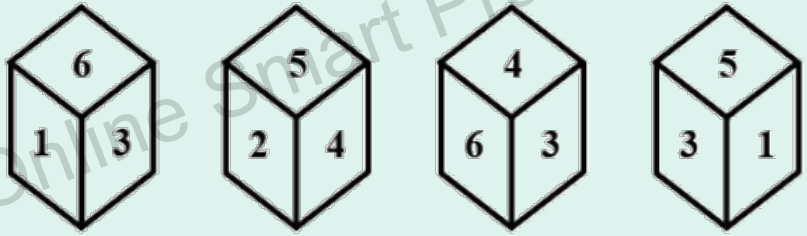

four different positions of the same dice are shown. The xix faces of which are numbered 1 to 6. Select the number that will be on the face opposite to the one showing '2'.

A. 5
B. 3
C. 4
D. 6

Asian Online Smart Practice

Mirror Image

SSC CGL Tier-1

9 Dec, 2022 Shift 1 (9:00-10:00 am)

42.

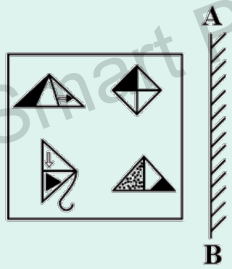

Select the correct mirror image of the given figure when the mirror is placed at 'AB' as shown.

A. 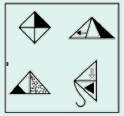

B. 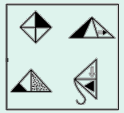

C. 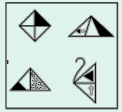

D. 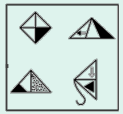

Asian Online Smart Practice

Mirror Image

SSC CGL Tier-1

9 Dec, 2022 Shift 2 (11:45-12:45 pm)

43.

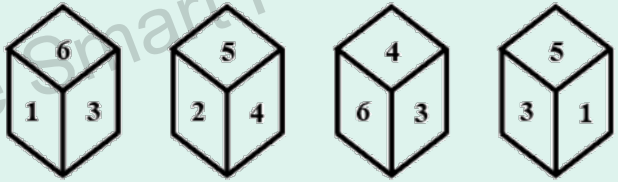

Four different positions of the same dice are shown, the six faces of which are numbered 1 to 6. Select the number that will be on the face opposite on the face opposite to the one showing '3'.

A. 5
B. 6
C. 1
D. 2

Asian Online Smart Practice

Mirror Image

SSC CGL Tier-1

9 Dec, 2022 Shift 2 (11:45-12:45 pm)

44.

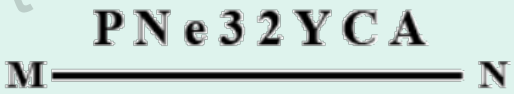

Select the correct mirror image of the given figure when the mirror is placed at MN as shown below.

A. 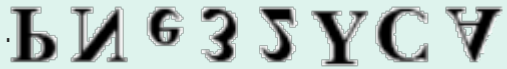

B. 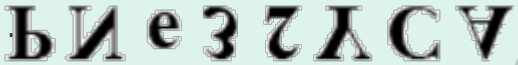

C. 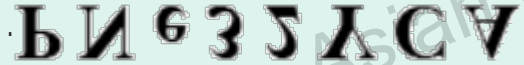

D. 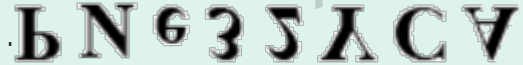

Asian Online Smart Practice

Mirror Image

SSC CGL Tier-1

9 Dec, 2022 Shift 3 (2:30 -3:30 pm)

45.

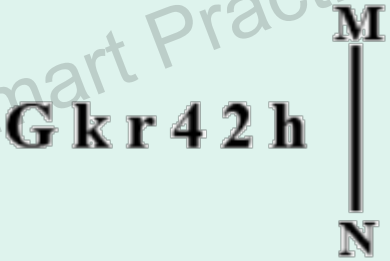

Select the correct mirror image of the given combination when the mirror is placed at line MN as shown.

A. 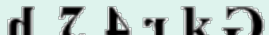

B.

C. 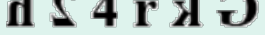

D. 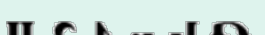

Asian Online Smart Practice

Mirror Image

SSC CGL Tier-1

9 Dec, 2022 Shift 3 (2:30 -3:30 pm)

46.

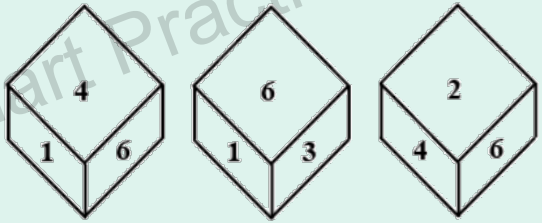

Figure 1 Figure 2 Figure 3

Three different positions of the same dice are shown. Find the number on the face opposite the face showing '1'.

A. 2
B. 6
C. 3
D. 4

Asian Online Smart Practice

Mirror Image

SSC CGL Tier-1

9 Dec, 2022 Shift 4 (5:30-6:30 pm)

47. Select the correct mi1rnr image of the given combination when the mirror is placed at 'PQ' as shown below.

TRAUM8TIC

P

Q

A. ƆITOMUAꓤT

B. ƆIT8MUAꓤT

C. ƆIT8MAUꓤT

D. ƆITAMUAꓤT

Asian Online Smart Practice

Mirror Image

SSC CGL Tier-1

9 Dec, 2022 Shift 4 (5:30-6:30 pm)

48.

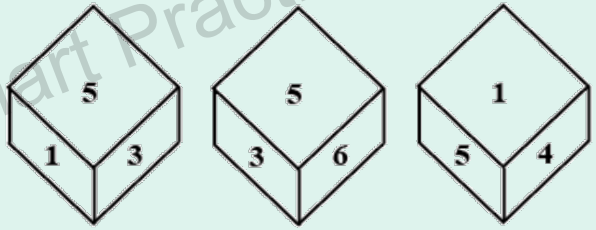

Figure 1 Figure 2 Figure 3

Three different positions of the same dice are shown. Find the number on the face opposite the face showing '3'.

A. 2
B. 1
C. 4
D. 6

Asian Online Smart Practice

Mirror Image

SSC CGL Tier-1

12 Dec, 2022 Shift 1 (9:00-10:00 am)

49.

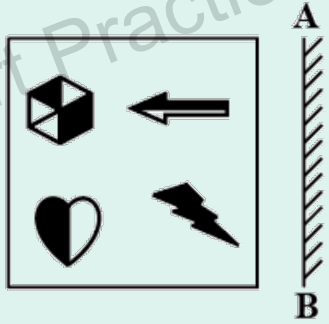

Select the correct mirror image of the given figure when the mirror is placed at AB as shown.

A. 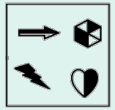

B. 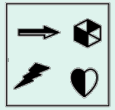

C. 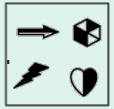

D. 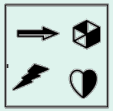

Asian Online Smart Practice

Mirror Image

SSC CGL Tier-1

12 Dec, 2022 Shift 1 (9:00-10:00 am)

50.

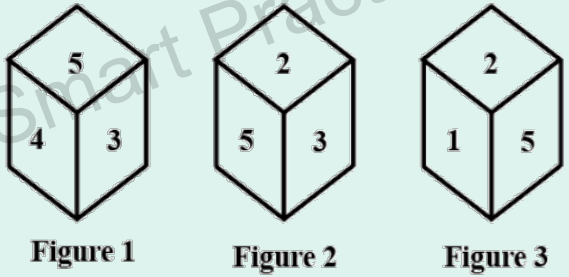

Figure 1 Figure 2 Figure 3

Three different positions of the same dice are shown (figures 1 to 3). Find the number on the face opposite to the face having '6'.

A. 5
B. 2
C. 1
D. 4

Asian Online Smart Practice

Mirror Image

SSC CGL Tier-1

12 Dec, 2022 Shift 2 (11:45-12:45 pm)

51.

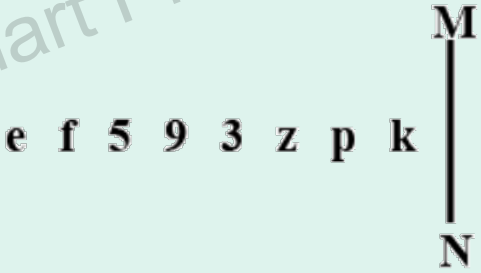

Select the correct mirror image of the given combination when the mirror is placed at MN as shown below.

A. 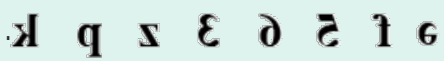

B. 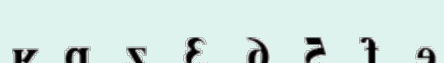

C. 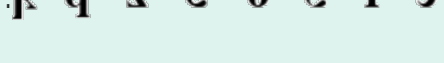

D. 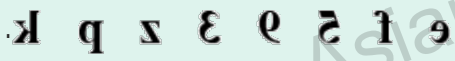

Asian Online Smart Practice

Mirror Image

SSC CGL Tier-1

12 Dec, 2022 Shift 2 (11:45-12:45 pm)

52.

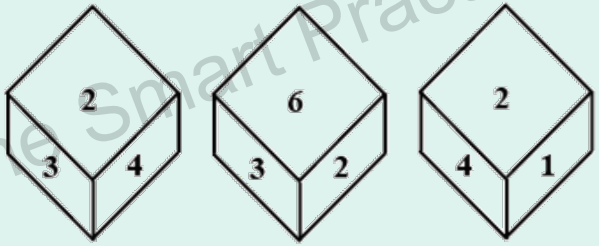

Figure 1 Figure 2 Figure 3

Three different positions of the same dice are shown. Find the number on the face opposite the face showing '2'.

A. 4
B. 3
C. 5
D. 6

Asian Online Smart Practice

Mirror Image

SSC CGL Tier-1

12 Dec, 2022 Shift 4 (5:30-6:30 pm)

53.

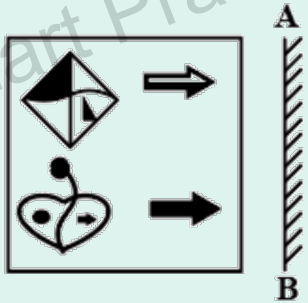

Select the correct mirror image of the given figure when the mirror is placed at AB as shown.

A. 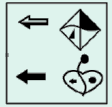

B. 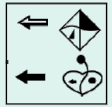

C. 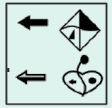

D. 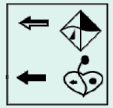

Asian Online Smart Practice

Mirror Image

SSC CGL Tier-1

12 Dec, 2022 Shift 4 (5:30-6:30 pm)

54.

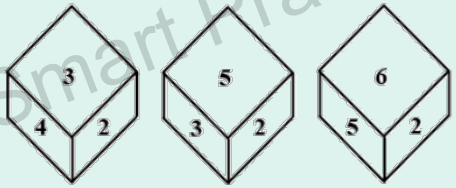

Figure 1 Figure 2 Figure 3

Three different positions of the same dice are shown. Find the number on the face opposite the face showing '6'.

A. 1
B. 2
C. 3
D. 5

Asian Online Smart Practice

Mirror Image

SSC CGL Tier-1

13 Dec, 2022 Shift 2 (11:45-12:45 pm)

55.

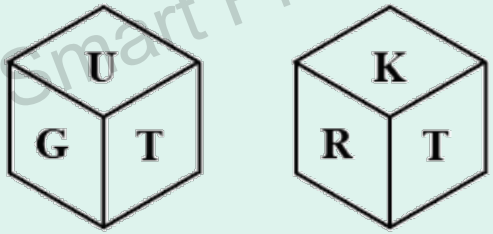

Six letters T, P, K, G, Rand U are written on different faces of a dice. Two positions of this dice are shown in the figure. Find the letter on the face opposite to K.

A. U
B. P
C. R
D. G

Asian Online Smart Practice

Mirror Image

SSC CGL Tier-1

13 Dec, 2022 Shift 3 (2:30 -3:30 pm)

56.

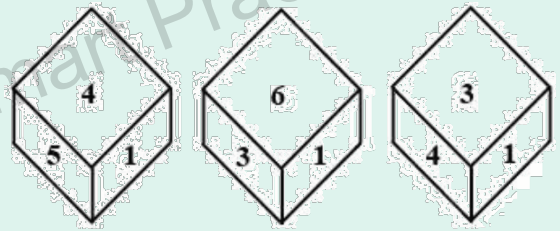

Figure 1 Figure 2 Figure 3

Three different positions of the same dice are shown. Find the number on the face opposite the face showing '1'.

A. 4
B. 3
C. 2
D. 6

Asian Online Smart Practice

Mirror Image

SSC CGL Tier-1

13 Dec, 2022 Shift 3 (2:30 -3:30 pm)

57.

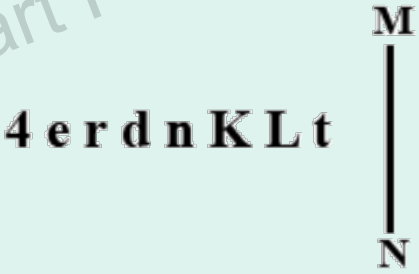

Select the correct mi1ror image of the given combination when the mi1-ror is placed at MN as shown below.

A. 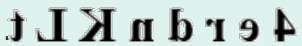

B.

C. 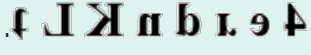

D.

Asian Online Smart Practice

Mirror Image

Asian Online Smart Practice

Answer key											
1	A	11	B	21	D	31	D	41	B	51	C
2	A	12	A	22	C	32	A	42	A	52	C
3	D	13	A	23	A	33	A	43	D	53	A
4	B	14	D	24	A	34	D	44	C	54	C
5	A	15	A	25	B	35	D	45	D	55	A
6	D	16	C	26	C	36	B	46	A	56	C
7	D	17	A	27	B	37	B	47	B	57	A
8	B	18	B	28	C	38	A	48	C		
9	D	19	A	29	B	39	A	49	C		
10	B	20	A	30	C	40	C	50	A		